Fecha: / /

Nombre: _____

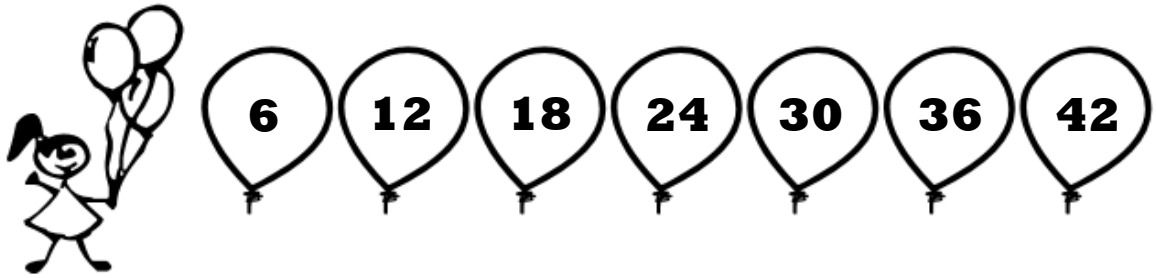

– Identifica los tipos de serie y su respectivo patrón

Tipo: _____

Patrón: _____

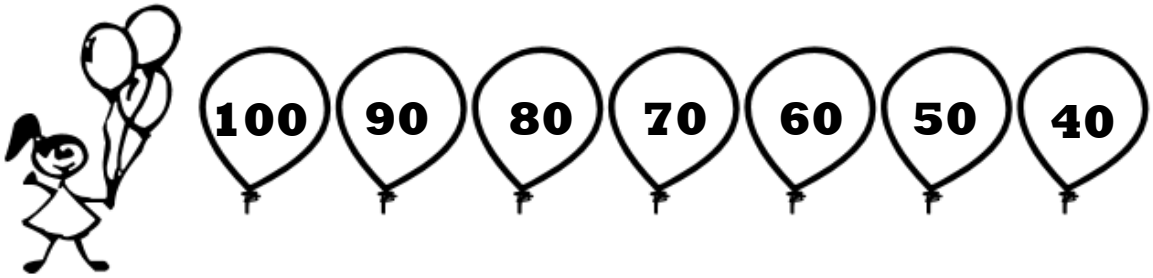

Tipo: _____

Patrón: _____

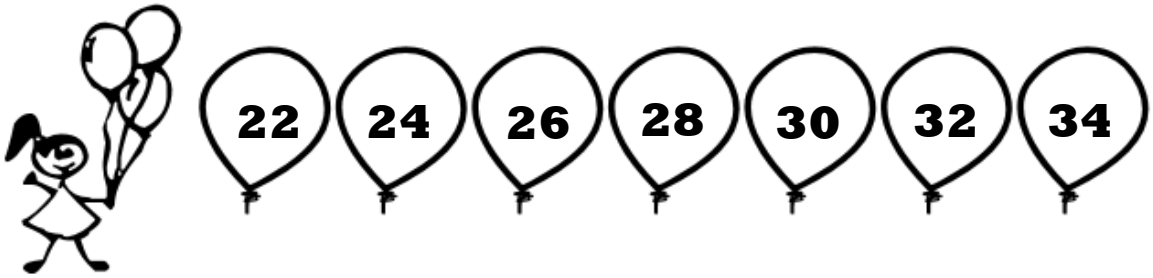

Tipo: _____

Patrón: _____

Fecha: / /

Nombre: _____

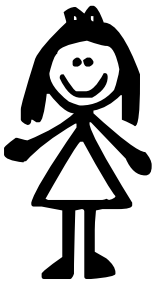

– Completa las siguientes series numéricas

5 ___ 15 ___ ___ 30

___ 40 ___ 50 55 ___

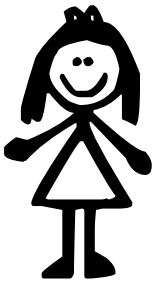

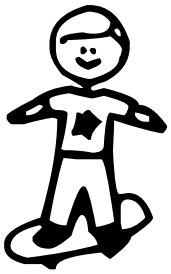

24 ___ ___ 18 ___ ___

12 ___ ___ 6 ___ 2

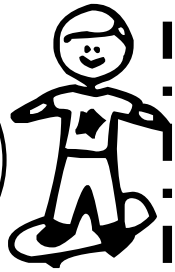

Fecha: / /

Nombre: _____

– Escribe una serie progresiva con patrón de sumar 3

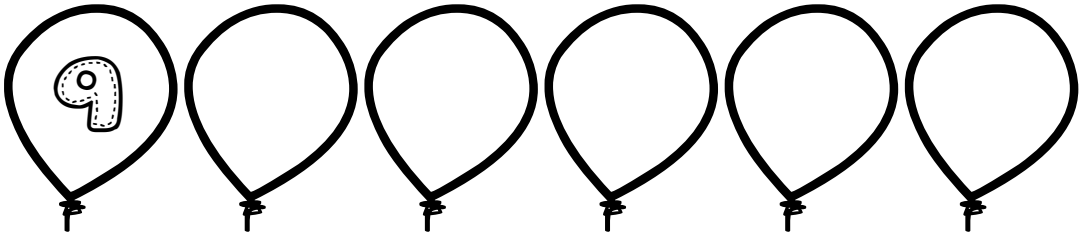

– Escribe una serie regresiva con patrón de restar 4

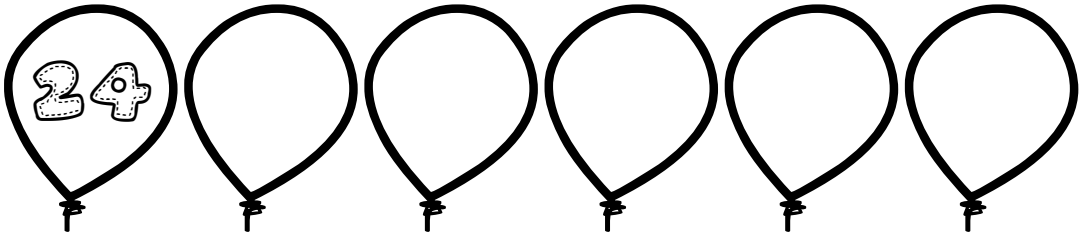

– Escribe una serie progresiva con patrón de sumar 10

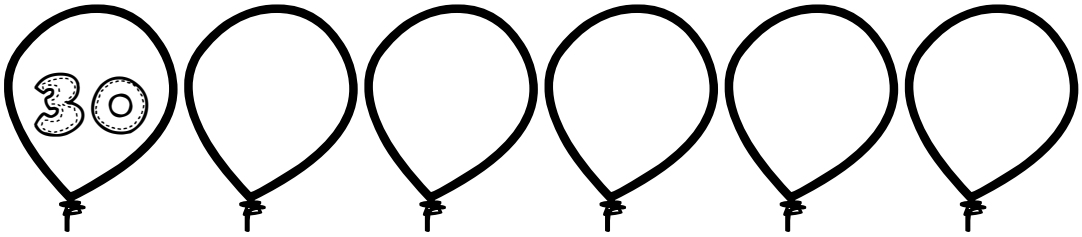